SOCIAL STUDIES

Assignments

for

10th Class

Prepared by:

Rambabu Sunkari, SA(SS)

ZPHS, Garudabilli, VIZIANAGARAM DT

DCEB

VZM

SOCIAL STUDIES – 10th CLASS

ASSIGNMENT – 1

Topic: India: Relief Features

20 M

MCQ **6X1/2 = 3 M**

1. **What is the time difference between IST and GMT?** ( )
   a) +4.30 h. b) -4.30 h. c) +5.30 h. d) -5.30 h.
2. **India originated from this land mass.** ( )
   a) Angara b) Laurasia c) Gondwana d) Tetheas
3. **Mawkdok Dympep valley situated in which state.** ( )
   a) J&K b) Meghalaya c) Assom d) Sikkim
4. **Siwaliks called as ___** ( )
   a) J&K – Jammu hills b) Himachal Pradesh – Mishmi hills
   c) Assom – Cachar d) All of the above
5. **Andhrapradesh stands in which place in length of coastal line.** ( )
   a) 1 b) 2 c) 3 d) 4
6. **Arkan Yoma mountains are in _** ( )
   a) Nepal b) Mayanmar c) Bangkadesh d) India

1 MARK QUESTIONS **5X1 = 5 M**

7. **What is Peninsula? Give example.**
8. **What is Laurasia (Angara land)?**
9. **What are Duns? Give examples.**
10. **What is Doab?**
11. **Name the tributaries of the Indus?**

2 MARK QUESTIONS **2X2 = 4 M**

12. **Examine the map and imagine that India is located in the Arctic Circle. How your life would be different?**
13.

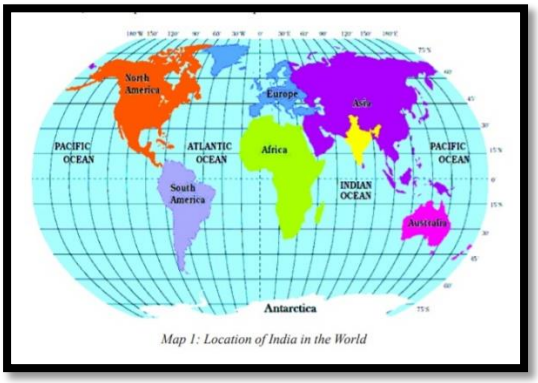

Read the following map and write the location of India.

Map 1: Location of India in the World

4 MARK QUESTIONS **2X4 = 8 M**

14. How the Himalayas support to Indian Agriculture?

15.

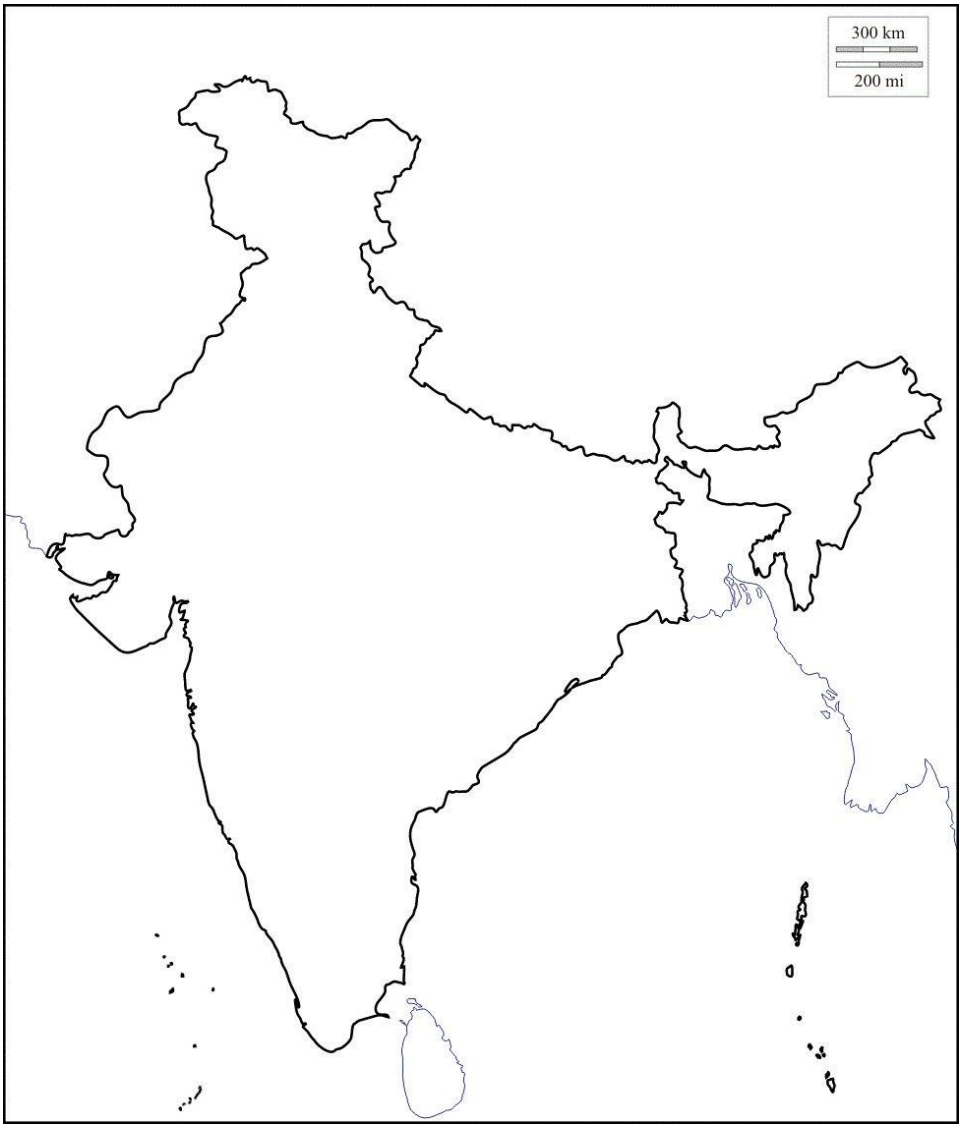

Point out the following aspects in India out line map.

a. The mountain range where K2 peak situated

b. The Plateau Which is rich in minerals

c. The mountain range which is caused for Forming Thar Desert

d. The south most latitude in degrees

DCEB

VZM

SOCIAL STUDIES – 10th CLASS

ASSIGNMENT – 2

Topic: Ideas of Development

20 M

MCQ **6X1/2 = 3 M**

1. **Which is the other developmental goal than income.** ( )
   a) Equal wages b) reliable pension c) Job security d) All of the above
2. **How many years human being lived as hunter gatherers?** ( )
   a) 2 lakh b) 1 lakh c) 12000 d) 400
3. **Which country stand best rank than India in HDR - 2013.** ( )
   a) Srilanka b) Bangladesh c) Pakistan d) Nepal
4. **Literacy Rate considered the people age with __** ( )
   a) 5 years above age group b) 6 years above age group
   c) 7 years above age group d) 4 years above age group
5. **Himachalpradesh spent how much money per child education in 2005.** ( )
   a) 1049 Rs b) 2005 Rs c) 1149 Rs d) 2001 Rs
6. **Chamba village located in _____** ( )
   a) Andhrapradesh b) Tamilinadu c) Assom d) Himachalpradesh

1 MARK QUESTIONS **5X1 = 5 M**

7. **What are the measures of development?**
8. **What is Infant Mortality Rate?**
9. **What are public facilities?**
10. **Why do different persons have different notions of development?**
11. **What are the Education and health indicators?**

2 MARK QUESTIONS **2X2 = 4 M**

12. **What may be the development for one may not be the development for the other. It may even be destructive for the other. Explain with example.**
13. **Read the following table and answer the following questions.**

Table 5 **Some data regarding India and its neighbours for 2013**

Country	Per Capita Income in $	Life expectancy at birth (Years)	Average years of schooling	Expected years of schooling	Human Development Index (HDI) rank in the world
Sri Lanka	5170	75.1	9.3	12.7	92
India	3285	65.8	4.4	10.7	136
Pakistan	2566	65.7	4.9	7.3	146
Myanmar	1817	65.7	3.9	9.4	149
Bangladesh	1785	69.2	4.8	8.1	146
Nepal	1137	69.1	3.2	8.9	157

a) **Which country stand better position than India?**
b) **India's life expectancy as per HDR 2013?**

4 MARK QUESTIONS **2X4 = 8 M**

14. Write a paragraph on your notion of what India should do, or achieve, to Become a developed country.

15.

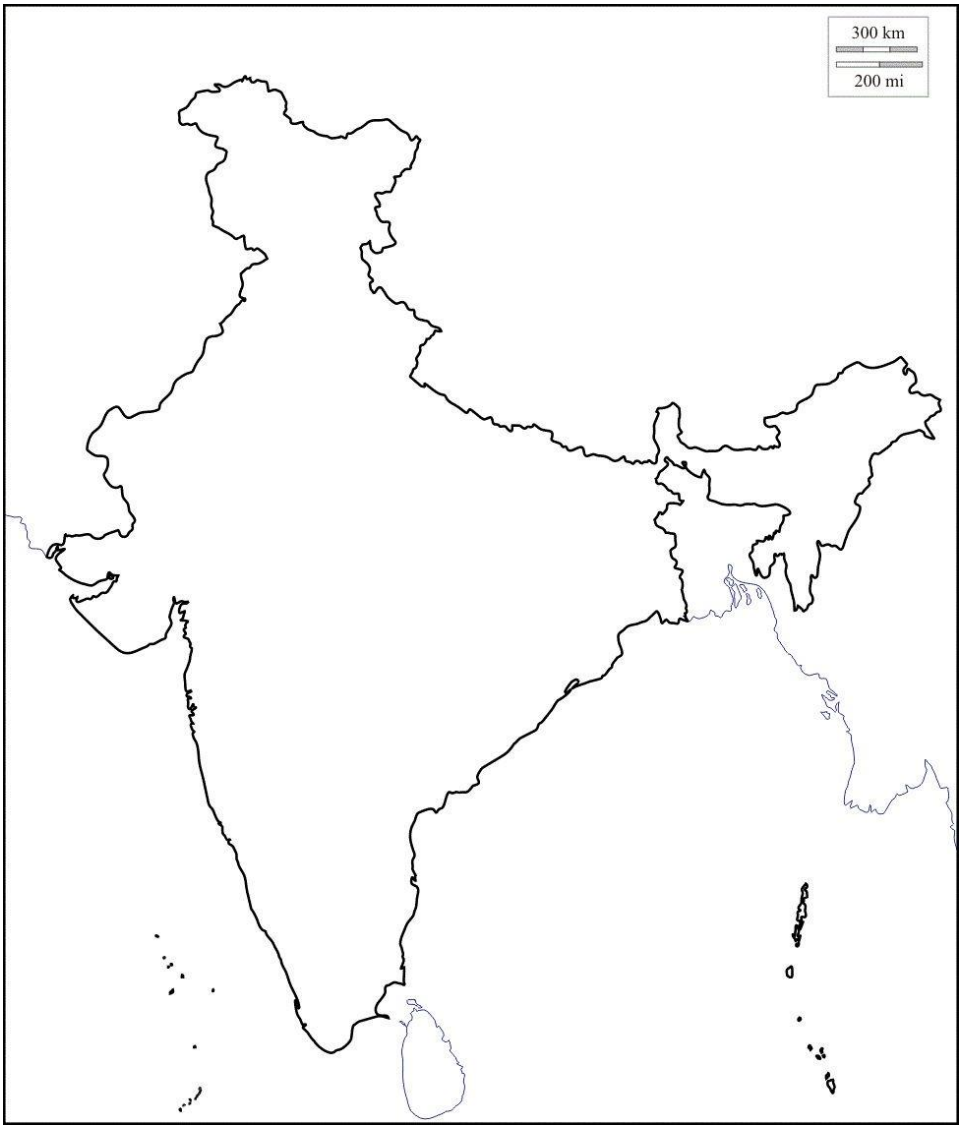

Point out the following states and countries in India out line map

a. The state which where education revolution took place

b. Punjab

c. Nepal

d. Bihar

DCEB VZM

SOCIAL STUDIES – 10th CLASS

ASSIGNMENT – 3

Topic: Production and Employment

20 M

MCQ **6X1/2 = 3 M**

1. **What is the share of organized,unorganised sectors in employment** ( )
   a) 8% ,92% b) 92% ,8% c) 50%,50% d) 49%,51%
2. **What is the trend in employment of agriculture from 1972-73 to 2009-10.** ( )
   a) Increase b) Decrease c) No change d) Stable
3. **Which sector provide major share of employment in 2009-10.** ( )
   a) Agriculture b) Industry c) Service d) None of these
4. **Which is the odd one** ( )
   a) Priest b) Astronaut c) Courier d) Potter
5. **Which aspect belongs to organized sector** ( )
   a) Job security b) Specific working hours c) Health facilities d) All of the above
6. **Which sub-sector in service gave high share of GDP in 2009-10** ( )
   a) Trade, hotels, transport & communication b) Finance, insurance & real estate
   c) Community, social & personal services d) The above all

1 MARK QUESTIONS **5X1 = 5 M**

7. **Final goods conceded in calculation of GDP. Why?**
8. **Why didn't the employment shift out of agriculture sector even now?**
9. **What is underemployment?**
10. **What is organized sector?**
11. **What are the aspects in agriculture sector?**

2 MARK QUESTIONS **2X2 = 4 M**

12. **What are the differences between Intermediate goods and Final goods?**
13.

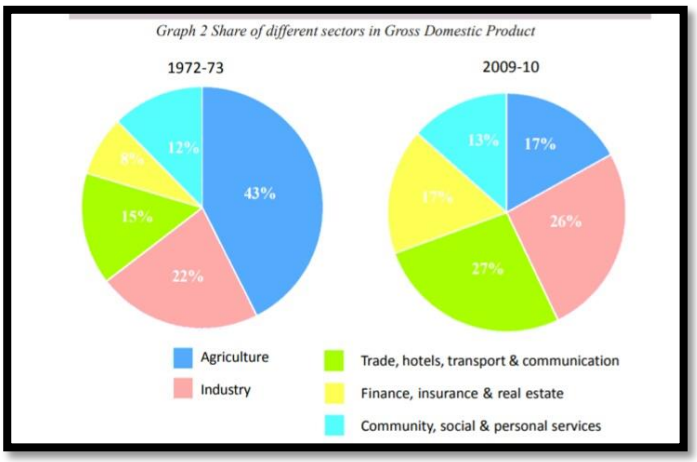

Read the following Pie chart and answer the following questions.

a. Which sectors share increased from 1972-73 to 2009-10?
b. Which sectors share decreased from 1972-73 to 2009-10?

4 MARK QUESTIONS **2X4 = 8 M**

14. What is GDP? How we estimate GDP?

15. **Make a Pie chart on the below table.**

Table: 1 Distribution of Workers in India, 2009-2010 (%)

Sector	Place of Residence		Sex	
	Rural	Urban	Male	Female
Agriculture Sector	68	8	47	69
Industry Sector	17	34	34	16
Services Sector	15	58	19	15
Total	100	100	100	100

DCEB

VZM

SOCIAL STUDIES – 10th CLASS

ASSIGNMENT – 4

Topic: Climate of India

20 M

MCQ **6X1/2 = 3 M**

1. **The bulk annual rainfall in India is received from which monsoons?** ( )
   a) South- East b) South- West c) North-east d) All of the above
2. **October heat occurs during this season** ( )
   a) Winter b) Summer c) Retreating Monsoons d) Advanced monsoons
3. **Mango showers occurs during this season** ( )
   a) Winter b) Summer c) Retreating Monsoons d) Advanced monsoons
4. **Monsoon burst or break first takes place in ….** ( )
   a) Kerala b) Gujarat c) Tamilinadu d) Andhrapradesh
5. **The upper air currents are known as..** ( )
   a) Jet steams b) Loo c) Mistral d) Mango showers
6. **German word trade means…** ( )
   a) Commerce b) Monsoon c) Track d) Jetstream

1 MARK QUESTIONS **5X1 = 5 M**

7. **What are climographs/ Climatographs?**
8. **What are the elements of Climate and weather?**
9. **What are Jet Streams?**
10. **What is Greenhouse Effect?**
11. **Expand IPCC.**

2 MARK QUESTIONS **2X2 = 4 M**

12. **How, latitudes influence on Climate?**
13.

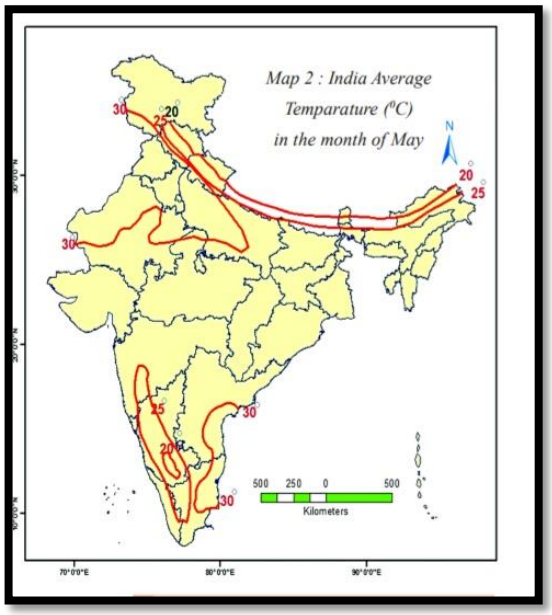

Read the following map and answer the following questions.

a) Name any twostate which were rocorded 30 degress c.?
b) Why 20 degrees Cen. circles formed near 25 degrees Cen. temperature areas?

4 MARK QUESTIONS **2X4 = 8 M**

14.

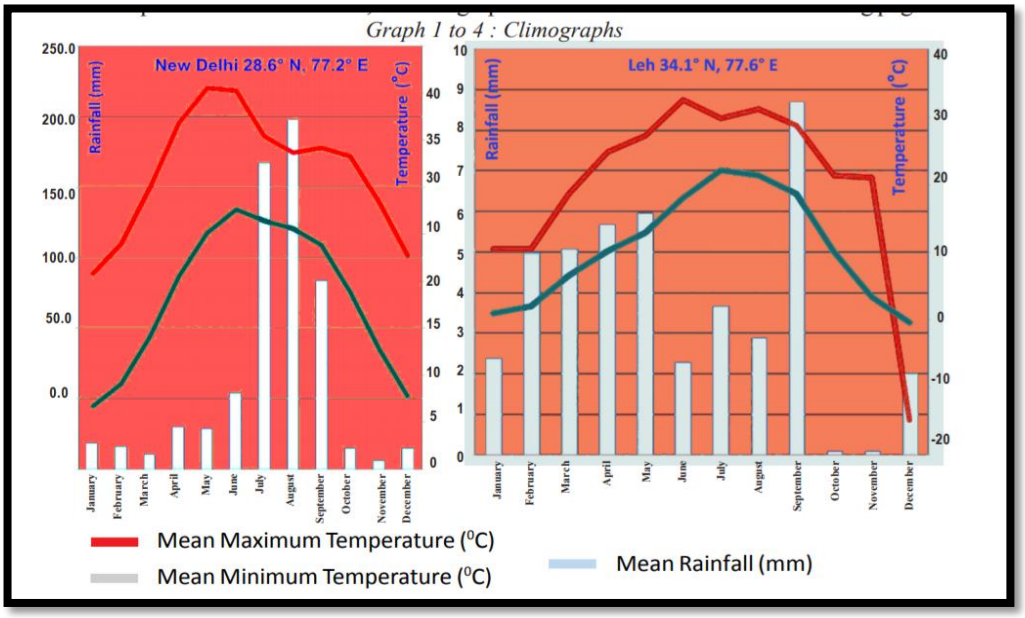

Read the following Climographs and answer the below questions

a) **Which are the hottest months in New Delhi?**

b) **Which month receives high rainfall in Leh?**

c) **What is the main cause for temperature differences in New Delhi and Leh?**

d) **New Delhi recives high rainfall during which monsoon season?**

15.

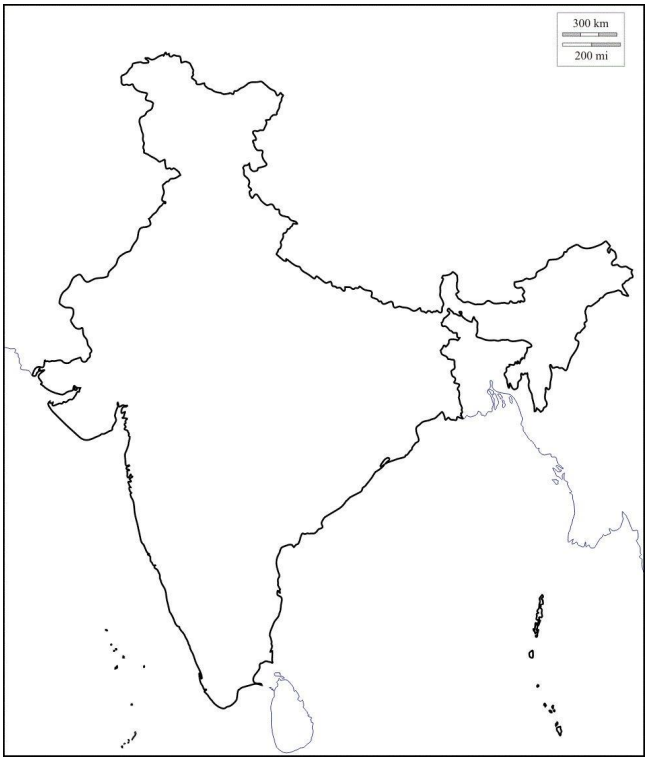

Point out the following places in India out line map

a. Leh

b. New Delhi

c. Jaipur

d. Chennai

DCEB

VZM

SOCIAL STUDIES – 10th CLASS

ASSIGNMENT – 5

Topic: Indian Rivers and Water Resources

20 M

MCQ **6X1/2 = 3 M**

1. **Most of the peninsular rivers flow towards east Due to …** ( )
   a) Deccan plateau is slanting towards east b) Bay of Bengal is in the east
   c) Their origin is in the western ghats d) Their origin is near to the sea
2. **The process of releasing water vapor into the atmosphere by plants is called ..** ( )
   a) Transpiration b) Precipitation c) Evaporation d) Sublimation
3. **The Largest peninsular river is ….** ( )
   a) Krishna b) Kavery c) Godavari d) Penna
4. **The Himalayan rivers are …** ( )
   a) Rain fed b) Perennial c) a&b d) None of the above
5. **Contour Trenches are dug on hill slopes to control ….** ( )
   a) Erosion b) Floods c) Cyclones d) Famines
6. **Which is not related to in- flows** ( )
   a) Precipitation b) Ground water c) Surface flowd) Evapotranspiration

1 MARK QUESTIONS **5X1 = 5 M**

7. **Which states are sharing the Tungabhadra water.**
8. **Define watershed?**
9. **Name some water harvesting structures.**
10. **What is the formula of "Inflow"?**
11. **What is evaporation?**

2 MARK QUESTIONS **2X2 = 4 M**

12. **Which aspects of farming practices were regulated in the context of Hiware Bazar to improve the water conservation?**
13.

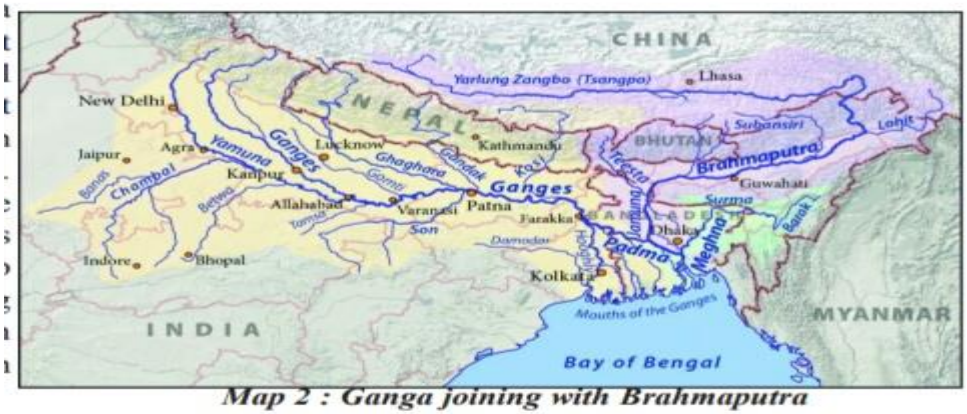

Read the following map and answer the below questions.

Map 2 : Ganga joining with Brahmaputra

a. **New Delhi situated on which river bank?**

b. **A important city which is located on the bank of Gomati?**

Se4 MARK QUESTIONS **2X4 = 8 M**

14. Make a list of challenges faced in water resources in the Tungabhadra basin. Identify The solutions that have been discussed in the context of these problems either in this chapter or elsewhere in different classes

15.

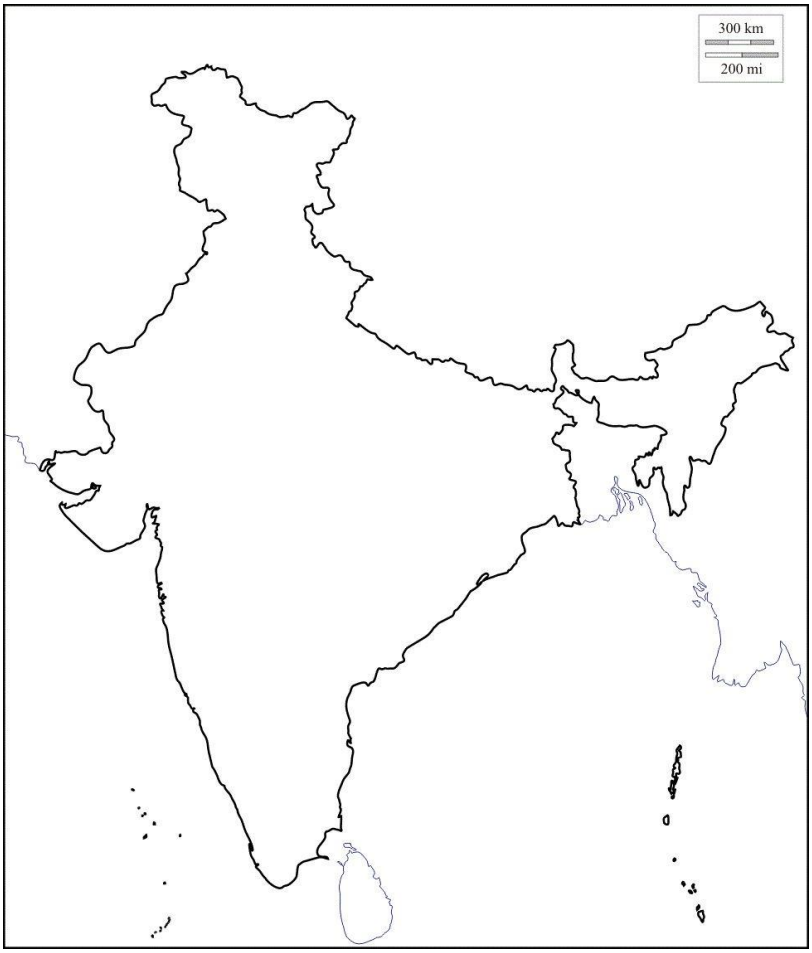

Point out the following rivers in India out line map

a. The river which flows rift valley

b. The second largest peninsular river

c. The river which has the name Padma in Bangladesh

d. The river which flows through the Thar desert

DCEB

VZM

SOCIAL STUDIES – 10th CLASS

ASSIGNMENT – 6

Topic: The People

20 M

MCQ **6X1/2 = 3 M**

1. **Population census is taken for every …years** ( )
   a) 1 b) 5 c) 10 d) 15
2. **Sex ratio calculated per every …. Males** ( )
   a) 100 b) 1000 c) 10000 d) 100000
3. **Factors for population change…** ( )
   a) Births b) Deaths c) Migration d) All of the above
4. **Sex Ratio of Andrapradesh in 2011** ( )
   a) 997 b) 943 c) 857 d) 1058
5. **First complete census taken in India in the year ….** ( )
   a) 1872 b) 1882 c) 1871 d) 1881
6. **Who organize the census** ( )
   a) Central government b) State government c) Census of India d) All the above

1 MARK QUESTIONS **5X1 = 5 M**

7. **What is a Census? Why it is conducted?**
8. **What is Age Structure?**
9. **What is the Literacy rate?**
10. **How is an agricultural labourer different from a cultivator?**
11. **What is Fertility Rate?**

2 MARK QUESTIONS **2X2 = 4 M**

12. **What is Age Structure?**
13.

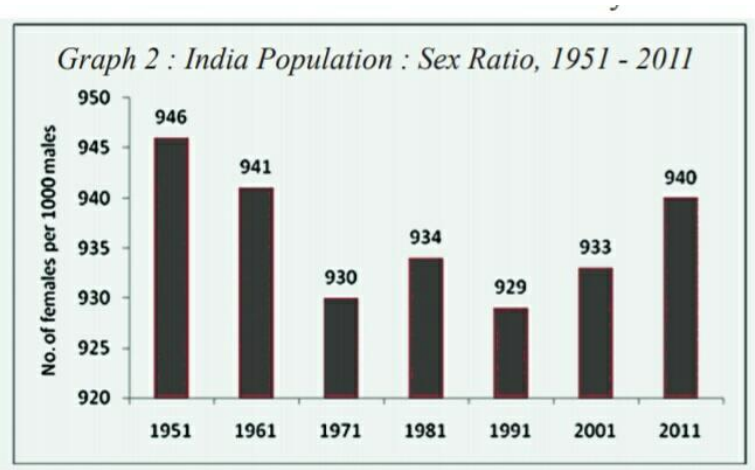

Read the following Bar Graph and answer the below questions.

a. In which year highest sex ratio Recorded?
b. In which year lowest sex ratio Recorded?

4 MARK QUESTIONS **2X4 = 8 M**

14. Give suggestion to control population?

15.

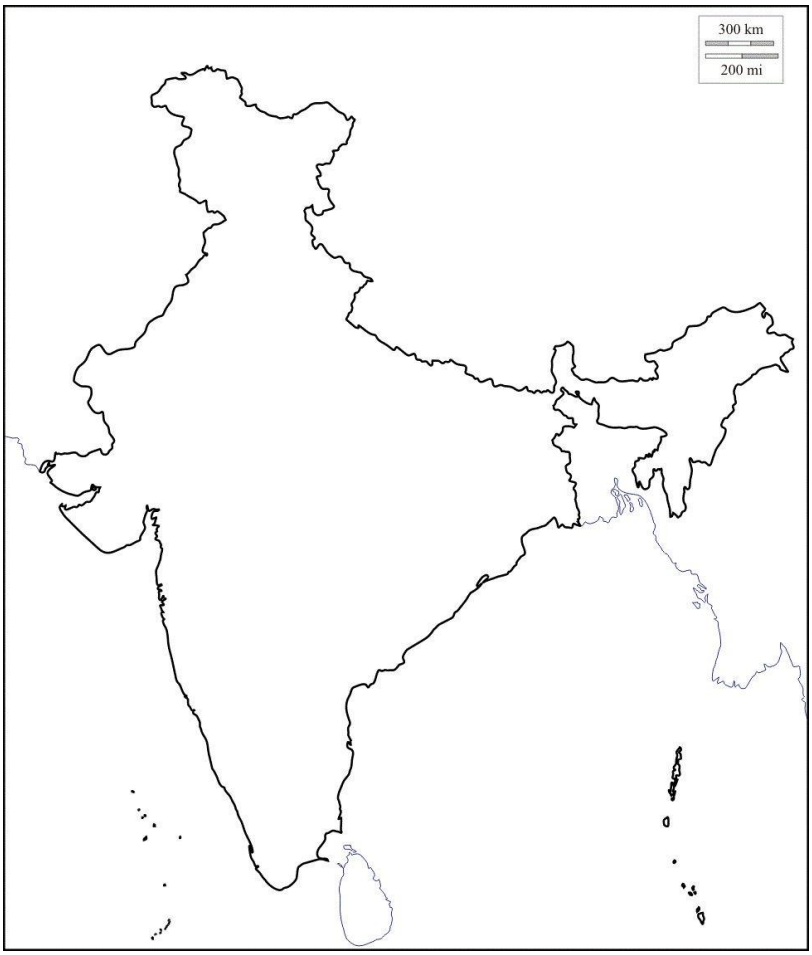

Point out the following States in India out line map

a. The state with highest sex ratio

b. The largest populated state

c. The lowest population density state

d. Andhrapradesh

DCEB

VZM

SOCIAL STUDIES – 10th CLASS

ASSIGNMENT – 7

Topic: People and Settlement

20 M

MCQ **6X1/2 = 3 M**

1. **Find out the correct statement.** ( )
   a) Shimla is the capital city of Himachalpradesh
   b) Shimla as designed for a population of 25000 only
   c) Now in Shimla 2 lakh people are there d) All the above
2. **Bhimbetka rock shelter is located in ….** ( )
   a) Maharastra b) Punjab c) Madhyapradesh d) Bhihar
3. **Solid wastage management project in Barahampuram was supported by… ( )**
   a) World bank b) ILO c) WTO d) IFC
4. The cities having population from 1 million to 10 million are called as ( )
   a) Mega cities b) Metropolitan cities c) Class 1 cities d) High class cities
5. Hithru international airport located in ( )
   a) London b) Bangkok c) New Delhi d) Hyderabad
6. Indhira Gandhi international airport located in ( )
   b) London b) Bangkok c) New Delhi d) Hyderabad

1 MARK QUESTIONS **5X1 = 5 M**

7. **What is a settlement?**
8. **What is an aerotropolis?**
9. **Expand IFC.**
10. **Expand BMC.**
11. **Give any two examples for Mega cities.**

2 MARK QUESTIONS **2X2 = 4 M**

12. **What are the basic concepts of a settlement?**
13. **How settlements change in human life style?**

4 MARK QUESTIONS **2X4 = 8 M**

16. What is urbanization? And what are the problems of urbanization?

17.

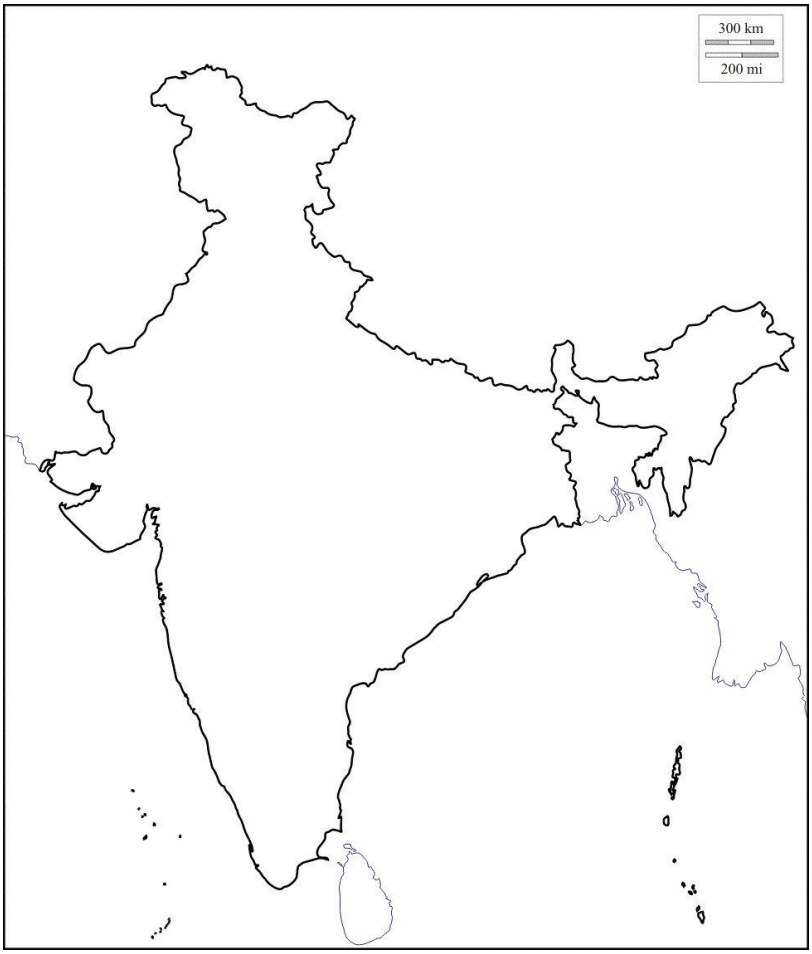

Point out the following Places in India out line map

a. The city where Rajiv Gandhi international airport located.

b. The city where Indira Gandhi international airport located.

c. Barahampuram

d. Odisha

DCEB VZM

SOCIAL STUDIES – 10th CLASS

ASSIGNMENT – 8

Topic: People and Migration

20 M

MCQ **6X1/2 = 3 M**

1. **The most common reason for male migration..** ( )
   a) Education b) Marriages c) Employment d) Health
2. **In India, according to national census surveys every … person is migrant.** ( )
   a) 3rd b) 4th c) 5th d) 6th
3. **Kopi means…..** ( )
   a) Small village b) Small town c) Small hut d) Small hamlet
4. **Koina Dam is in …… state** ( )
   a) Madhyapradesh b) Gujarat c) Rajastan d) Maharastra
5. **Onam is the largest festival in …… State** ( )
   a) Madhyapradesh b) Gujarat c) Kerala d) Maharastra
6. **Unskilled and semi-skilled workers migrate to these countries….** ( )
   a) Developing b) Developed c) Backward d) OPEC

1 MARK QUESTIONS **5X1 = 5 M**

7. **What is migration?**
8. **Why do people migrate?**
9. **Where do most urban migrants have to work?**
10. **Comment on women migrant workers?**
11. **Expand OPEC.**

2 MARK QUESTIONS **2X2 = 4 M**

12. **Name any two problems faced by migrant workers?**
13.

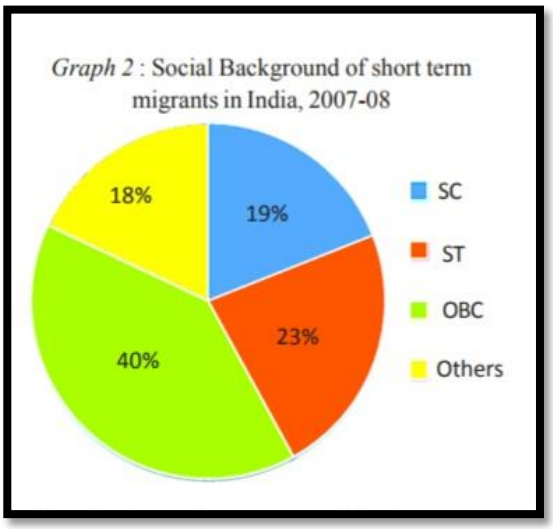

Read the following Pie Graph and comment on it in two sentences

3 MARK QUESTIONS **2X4 = 8 M**

14. Describe the similarities and differences between the impacts of internal and International migration.

15.

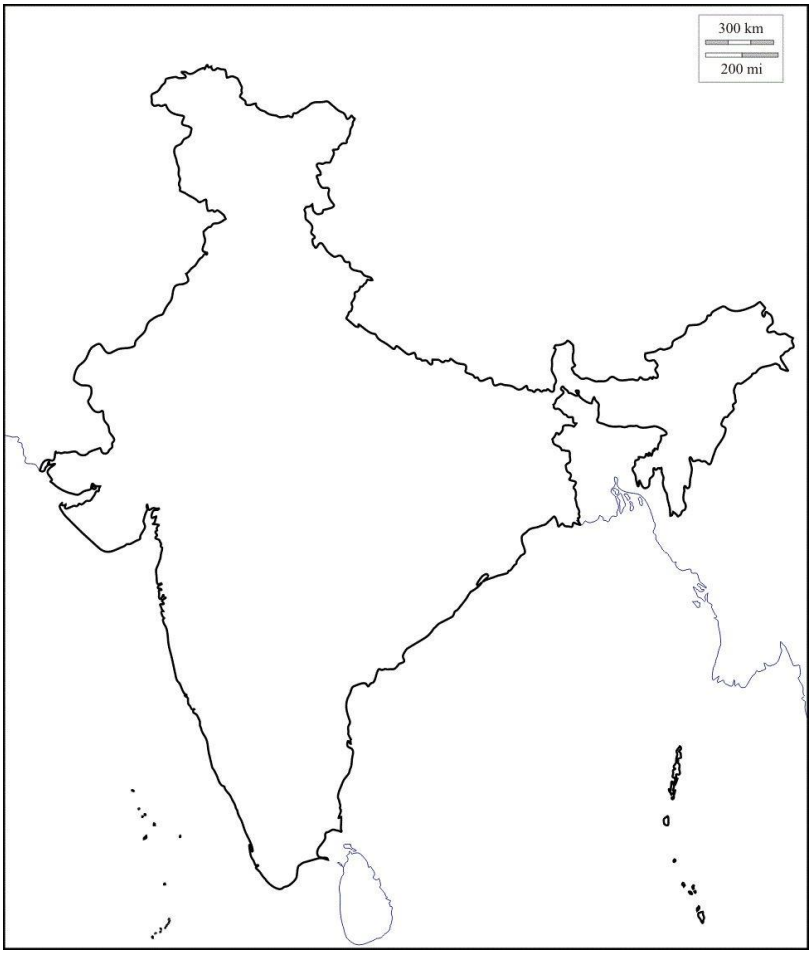

Point out the following States in India out line map

a. Maharashtra

b. Kerala

c. Tamilinadu

d. Andrapradesh

DCEB

VZM

SOCIAL STUDIES – 10th CLASS

ASSIGNMENT – 9

Topic: Rampur: A Village Economy

20 M

MCQ **6X1/2 = 3 M**

1. **Rampur located in which region.** ( )
   a) Indo-gangtic plains b) Deccan plateau c) Desert d) Coastal plains
2. **MNREGA is being implemented from …** ( )
   a) 2005 b) 2004 c) 2003 d) 2002
3. **Money spent on fertilizers in agriculture sector is called …** ( )
   a) Fixed b) Permanent c) Working d) Physical
4. **Physical capital includes ….** ( )
   a) Machines b) Tube wells c) Tools d) All of the above
5. **Most of irrigation in India based on tapping …. Water.** ( )
   a) River b) Oceans c) Underground d) wells
6. **HYV means …** ( )
   a) High Yield Variety b) High Young Variety
   c) High Yellow Variety d) High Yarn Variety

1 MARK QUESTIONS **5X1 = 5 M**

7. **What is a Hectare?**
8. **Who are small farmers?**
9. **What is working capital?**
10. **What is multiple cropping?**
11. **List the Non farming activities in Rampur.**

2 MARK QUESTIONS **2X2 = 4 M**

12. **Describe the production factors in diary activity?**
13.

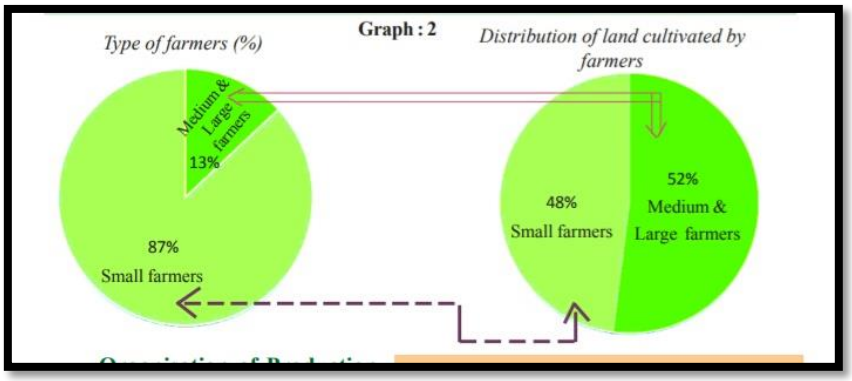

Read the following Pie Graph and comment on it in two sentences

4 MARK QUESTIONS **2X4 = 8 M**

14. **What are the economic activities in Rampur? Compare with your village?**
15. **Give suggestion to develop village economy?**

DCEB

VZM

SOCIAL STUDIES – 10th CLASS

ASSIGNMENT – 10

Topic: Globalisation

20 M

MCQ **6X1/2 = 3 M**

1. **The process of rapid integration of countries is known as…** ( )
   a) Liberalization b) Globalization c) Privatization d) LPG
2. **Removing trade barriers are known as…** ( )
   a) Liberalization b) Globalization c) Privatization d) LPG
3. **The money spent by MNCs to buy asserts in different countries is called…** ( )
   a) Liberalization b) Foreign investment c) Privatization d) LPG
4. **Import tax is a….** ( )
   a) Trade barrier b) Liberalization c) way to Globalization d) None
5. **Economic liberalization policy in India implemented from** ( )
   a) 1971 b) 1981 c) 1991 d) 2001
6. **Cargill foods is the company of** ( )
   a) India b) America c) South Korea d) Germany

1 MARK QUESTIONS **5X1 = 5 M**

7. **What is globalization?**
8. **What is Arab Spring?**
9. **What is foreign investment?**
10. **What are trade barriers? Give an example.**
11. **Expand MNC.**

2 MARK QUESTIONS **2X2 = 4 M**

12. **What are the criteria for selecting a site for operations of MNCs?**
13. **How many types of flows are there within international economic exchanges? What are they?**

4 MARK QUESTIONS **2X4 = 8 M**

14. **What are the impacts of Globalization on India?**
15. **What are the differences between the MNCs and other companies?**

DCEB
VZM

SOCIAL STUDIES – 10th CLASS
ASSIGNMENT – 11
Topic: Food Security

20 M

MCQ **6X1/2 = 3 M**

1. **How much percentage of adult women had chronic deficiency.** ( )
   a) 35% b) 14% c) 10% d) 28%
2. **The prevalence of chronic energy deficiency was heist in…** ( )
   a) Odissa b) Gujarat c) Uttarapradesh d) All
3. **Identify correct statement.** ( )
   a) A standard of 2100 Kilocalories required per a person per day in urban areas.
   b) A standard of 2400 Kilocalories required per a person per day in rural areas.
   c) The consumption of calories has gone down between 1983 and 2004 d) All of the above
4. **Identify correct statement.** ( )
   a) Per capita availability of food grains European countries is 700 grams
   b) Per capita availability of food grains USA is 850 grams
   c) India's Per capita availability of food grains is low than the above countries d) All
5. **Identify the wrong statement** ( )
   a) Buffer stocks are maintained by the FCI b) Anthyodaya cards issued to BPL people
   c)The consumption of calories increased between 1983-2004
   d)NIN head quarter located in Hyderabad
6. **National Institute of Nutrition located at** ( )
   a) New Delhi b) Mumbai c) Hyderabad d) Amaravathi

1 MARK QUESTIONS **5X1 = 5 M**

7. **What are nutri-cereals?**
8. **What is Buffer Stock?**
9. **What is Minimum Support Price ?**
10. **How is Availability of food grains per persons per day calculated?**
11. **Expand BMI.**

2 MARK QUESTIONS **2X2 = 4 M**

12. **How is Availability of food grains for the year calculated?**
13. **What is the difference between food production and food availability?**

4 MARK QUESTIONS **2X4 = 8 M**

14. **The production of food grains become low due to natural calamities. What steps that the government should take to raise availability of food grains?**
15. **How PDS helpful to increase the food security?**

DCEB

VZM

SOCIAL STUDIES – 10th CLASS

ASSIGNMENT – 12

Topic: Sustainable development with Equity

20 M

MCQ **6X1/2 = 3 M**

1. **Which state government sprayed Endosulfan by helicopter to protect cashew crop in 1976.** ( )
   a) Sikkim b) Kerala c) Uttarakhand d) Panjab
2. **Find the wrong statement** ( )
   a) Rachel carson wrote in the book " Silent Spring'' about the impact on birds and human beings of spraying DDT for mosquito control.
   b) Sikkim is the first state which follow complete organic forming
   c) Uttarakhand follows Sikkim in complete organic forming d) All are correct
3. **Jalsindhi village, which is submerged due to Sardhar Sarovar dam located in…( )**
   a) Gujarat b) Maharastra c) Madhyapradesh d) Panjab
4. **Zahirabadh is a village in which state present** ( )
   a) Andhrapradesh b) Telangana c) Madhyapradesh d) Kerala
5. **Uttarakahand implemented organic forming from** ( )
   a) 2014 b) 2015 c) 2016 d) 2017
6. **Alternative PDS implemented in** ( )
   a) Bherhampur b) Jalasind c) Zahirabad d) Chambal

1 MARK QUESTIONS **5X1 = 5 M**

7. **What is Sustainable Development?**
8. **What is Organic Farming?**
9. **Give two examples for the negative consequences rapid economic growth?**
10. **What our environment functions?**
11. **Expand DDT.**

2 MARK QUESTIONS **2X2 = 4 M**

12. **This is the land of our fore fathers. We have a right to it. If this is lost, then we will only get spades and pick axes, nothing else… "Says Bava Mahaliya. Can you explain the statement?**
13. **Why do you think modern method of lifting water has proved to be unsustainable?**

4 MARK QUESTIONS **2X4 = 8 M**

14. **What kind of environmental problems did the spread of green revolution create? What lesson does this have for the future.**

15.

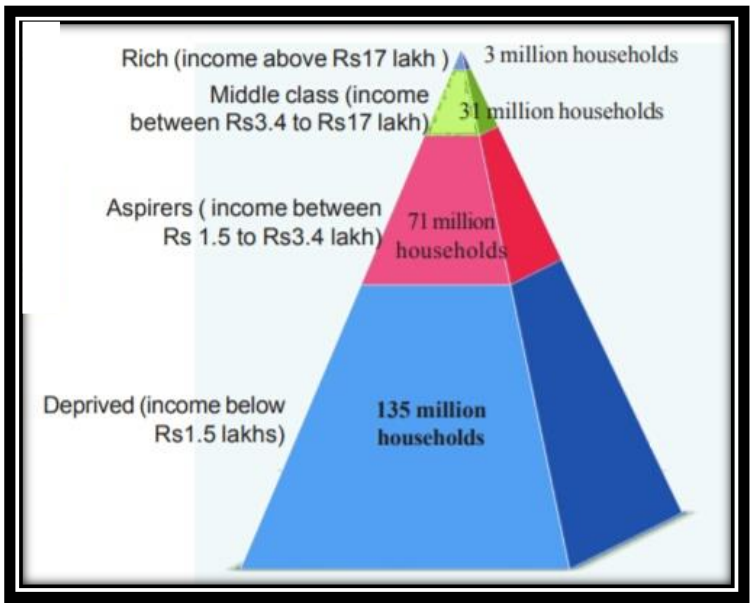

Comment on the following Pyramid Graph in four to five sentences.

DCEB

VZM

SOCIAL STUDIES – 10th CLASS

ASSIGNMENT – 13

Topic: The World Between Wars 1900-1950: Part -1

20 M

MCQ **6X1/2 = 3 M**

1. **In the beginning of 20th century world population was…. Billions** ( )
   a) 3.7 b) 2.4 c) 4.4 d) 1.6
2. **Principles of United Nations Organization…** ( )
   a) Preserve peace b) Upload human rights c) Prevent wars d) All
3. **Why 20th century called ''Age of Extremes''** ( )
   a) Established democratic governments instead of dictator governments
   c) The world experienced two world wars c) The great depression occurred d) All
4. **Result of ''1933 Enabling Act'' in Germany** ( )
   a) Dictatorship rule b) Colonial Rule c) Independent Nation d) Economy policy
5. **The immediate cause of World war-1** ( )
   a) Invasion on Poland b) Murder of Ferdinand c) Nazism d) Fascism
6. **Which countries were not invited to the Treaty of Versailles..** ( )
   a) Italy b) Japan c) Germany d) All

1 MARK QUESTIONS **5X1 = 5 M**

7. **What are the triple alliance countries?**
8. **What are the triple entente countries?**
9. **what is meant by Imperialism?**
10. **What is immediate cause of world war-II?**
11. **Expand USA.**

2 MARK QUESTIONS **2X2 = 4 M**

12. **Do you think industrialization has created the conditions for modern wars?**
13.

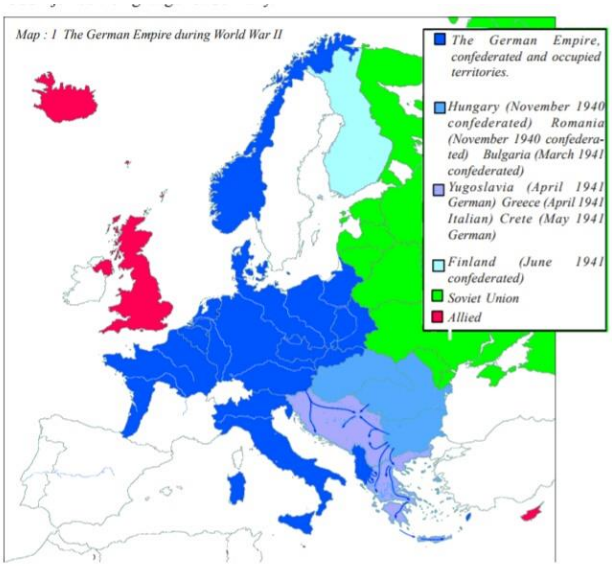

Comment on the following Europe map in two sentences.

4 MARK QUESTIONS **2X4 = 8 M**

14.

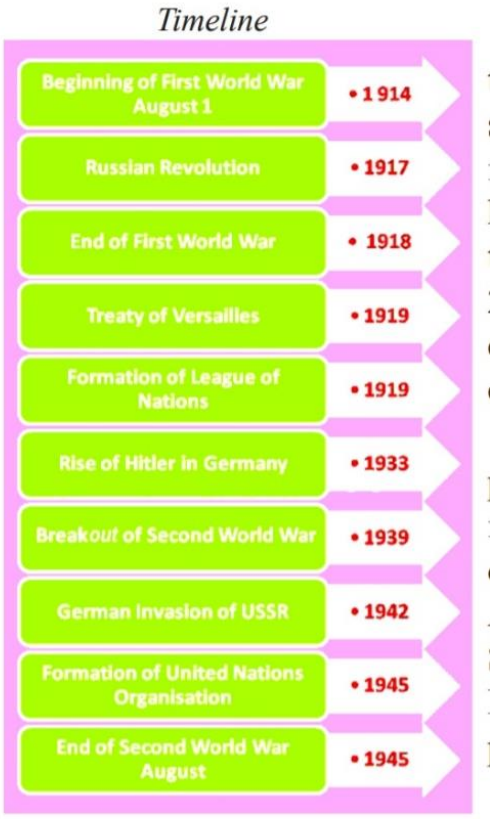

Read the following table and answer the below questions.

a. Write any two incidents which were held in 1945?
b. which treaty held international organisation formed after World war-I?
c. In which year German attack on USSR?
d. Russian revolution took place in Which year?

15.

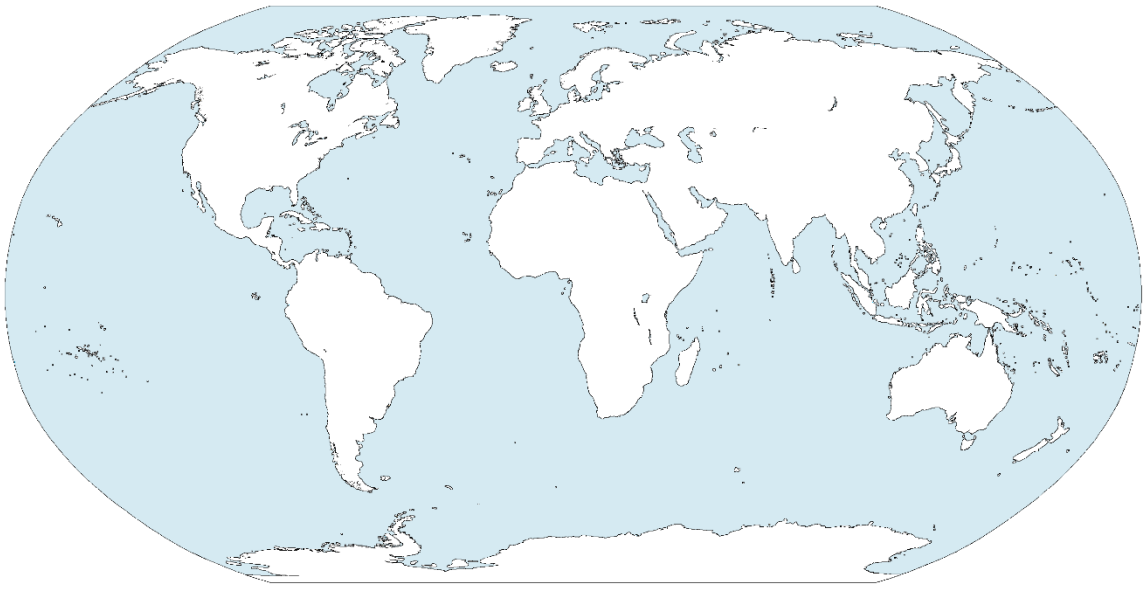

Point out the following countries in World out line map.

a. Leader of Triple entente.
b. Leading country of Triple Alliance
c. Headquarter of UNO
d. Headquarter of League of Nations

DCEB VZM

SOCIAL STUDIES – 10th CLASS

ASSIGNMENT – 14

Topic: The World Between Wars 1900-1950: Part -2

20 M

MCQ **6X1/2 = 3 M**

1. **Three R's with reference to the 'New Deal'.** ( )
   a) Religion, Reform, Recovery b) Relief, Recovery, Reform
   c)Racism, Revolution, Religion d) Rural, Reform, Revolution
2. **Genocide…** ( )
   a) Protestors rally b) War between Nations c) Civil war d) Mass murder of innocent people
3. **Germany's Genocidal war was against…** ( )
   a) Gypsies b) Polish civilians c) Jews, Disabled d) All
4. **Who played an important role in Commintern.** ( )
   a) Tagore b) Nehru c) M.N.Ray d) All
5. **Due to great depression … Americans were unemployed.** ( )
   a) 25% b) 30% c) 35% d) 40%
6. **Which country was badly effected by Great depression?** ( )
   a) Russia b) Germany c) USA d) Britain

1 MARK QUESTIONS **5X1 = 5 M**

7. **What is meant welfare state?**
8. **What was Gestapo?**
9. **What do you mean military alliances?**
10. **What is Marshal Plan?**
11. **Expand USSR.**

2 MARK QUESTIONS **2X2 = 4 M**

12. **Russian revolution brought in many changes in their societies. What were they?**
13.

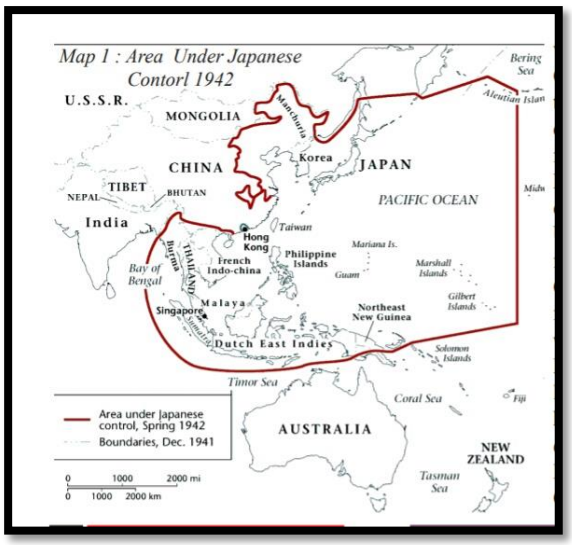

Read the following map and answer the below questions.

a. Name any countries which were not under control of Japan?
b. Name any countries which were under control of Japan?

4 MARK QUESTIONS **2X4 = 8 M**

14. List the measures taken under idea of welfare state under Great Depression and explain how similar or different they are from that of the reforms that emerged under the USSR?

15.

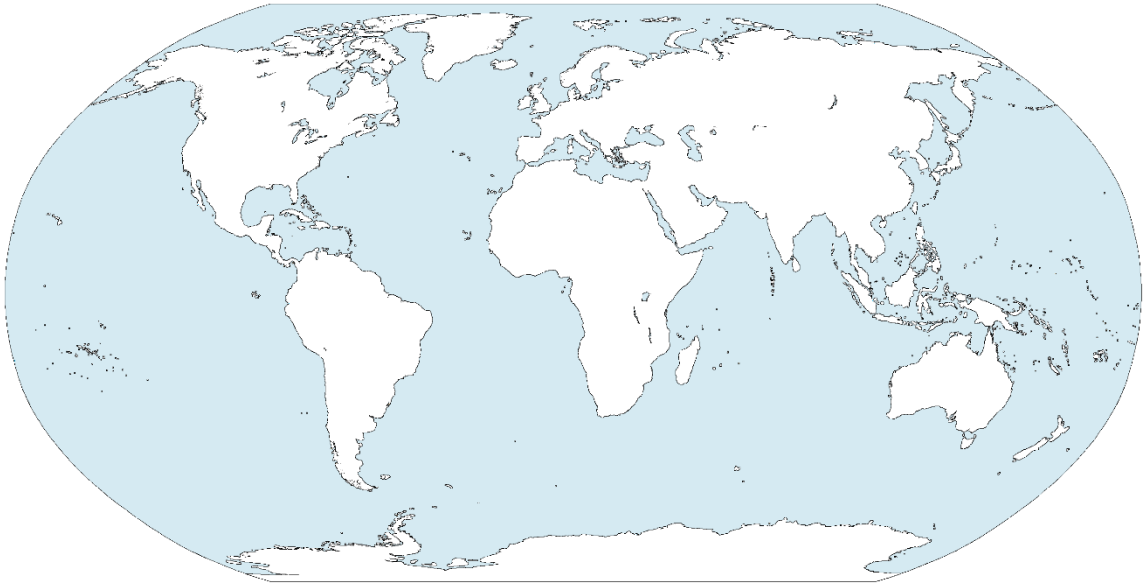

Point out the following countries in World out line map.

a. The country which socialist revolution took place
b. The country which Weimar republic formed
c. America
d. Austria

DCEB VZM

SOCIAL STUDIES – 10th CLASS

ASSIGNMENT – 15

20 M

Topic: National Liberation Movements in Colonies

MCQ **6X1/2 = 3 M**

1. **Why was the French afraid of making Vietnamese educated..** ( )
   a) In thought of questioning French domination
   b) In fear losing employment c) In view of high expenditure d) a & b
2. **Vietnamese went to the following country for modern education in 20th century.** ( )
   a) France b) China c) Japan d) Russia
3. **What is B-52** ( )
   a) Missile b) Satellite c) Bomb d) Flight
4. **A peace settlement was signed by the US and Vietnam in 1974 at** ( )
   a) Annam b) Geneva c) Paris d) New York
5. **Founder of Nigerian National Democratic Party..** ( )
   a) Herbert MacAulay b) Ken saro WiwA c) San-Yet-Sen d) Azikwe
6. **Vietnam was a colony of …** ( )
   a) Dutch b) France c) Spain d) Britain

1 MARK QUESTIONS **5X1 = 5 M**

7. **What is May 4th movement?**
8. **What is Pan Africanism?**
9. **What is Agent Orange?**
10. **Which country practicing a cruel practice of not allowing women to have fully grown feet?**
11. **Which country became the third largest exporter of rice in the world by 1931?**

2 MARK QUESTIONS **2X2 = 4 M**

12. **What was the difference between a landless peasant and landless worker?**
13.

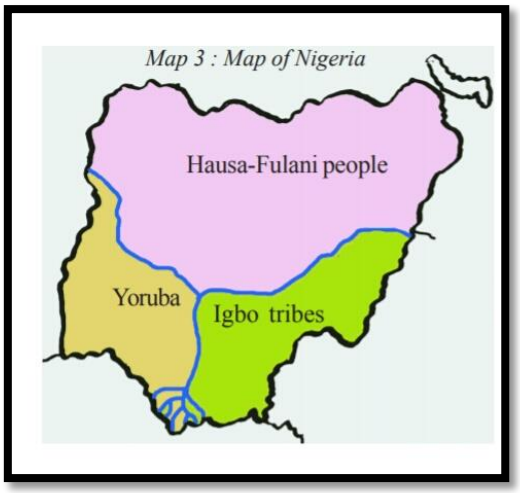

Write about the following map in two sentences

4 MARK QUESTIONS **2X4 = 8 M**

14. What are the challenges faced by the independent Nigerian nation. In what ways is it similar or different from the challenge faced by independent India?

15.

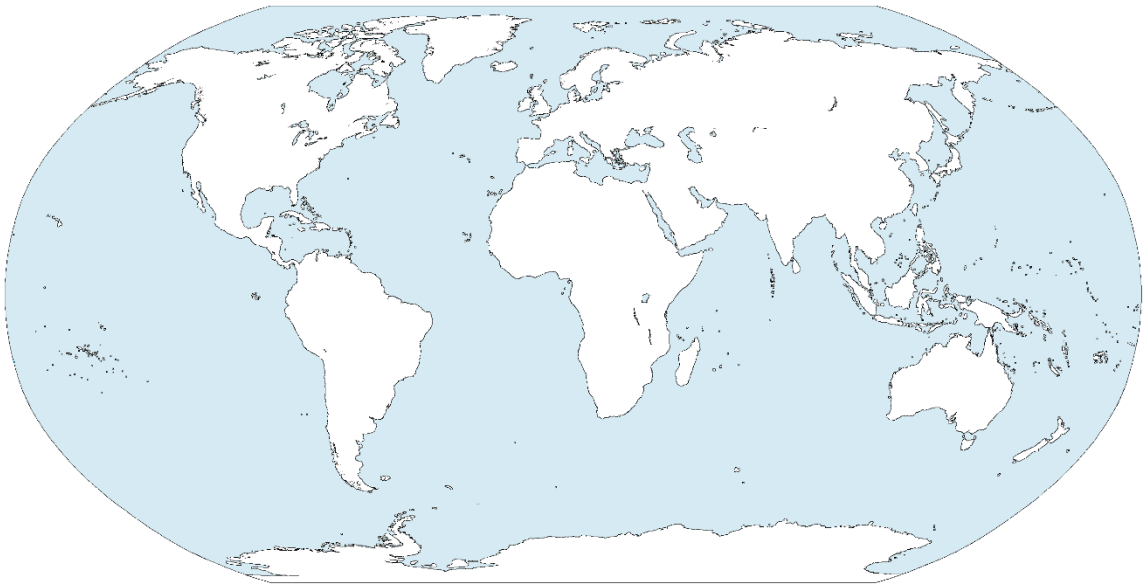

Point out the following countries in World out line map.

a. The country where May 4th revolution took place
b. Nigeria
c. Vietnam
d. The city where May 4th revolution held

DCEB

VZM

SOCIAL STUDIES – 10th CLASS

ASSIGNMENT – 16

20 M

Topic: National movement in India – Partition& Independence 1939-1947

MCQ **6X1/2 = 3 M**

1. **Who led Thebaga movement in West Bengal.** ( )
   a) Communist party b) Socialist party c) Kissan Sabha c) Hindhu Mahasabha
2. **Who abolished titles of Privy purse in India.** ( )
   a) Indhira Gandhi b) Nehru c) Rajiv Gandhi d) Lal bahudur sastri
3. **Do or Die slogan related to … movement.** ( )
   a) Vandemataram b) Quit India c) Non cooperation d) Salt satyagraha
4. **…. Was given charge of integration of states in 1947.** ( )
   a) Gandhji b) Ambedkar c) Patel d) Netaji
5. **Winsten Churchill belongs to …. Party.** ( )
   a) Democratic b) Conservative c) Labor d) Republic
6. **…. Was the last governor general of India.** ( )
   a) Mount Bataan b) Rajagopalachari c) Benthic d) Lord weevil

1 MARK QUESTIONS **5X1 = 5 M**

7. **Expand RSS?**
8. **Define Privy Purse?**
9. **Who is the writer of the Sare jahasi accha?**
10. **When was formed the Muslim league party?**
11. **Who is father of Nation?**

2 MARK QUESTIONS **2X2 = 4 M**

12. **In what way, the partition of India had an impact on the common people of India?**
13. **Why did the Indian soldiers form INA?**

4 MARK QUESTIONS **2X4 = 8 M**

14. **What are various reasons for the partition of India and Pakistan?**
15. **''Integration of various princely states in India was a challenging task ''is it true. Comment on?**

DCEB

VZM

SOCIAL STUDIES – 10th CLASS

ASSIGNMENT – 17

Topic: The Making of Independent India's Constitution

20 M

MCQ **6X1/2 = 3 M**

1. **First President of Independent India was _.** ( )
   a) Nehru b) Rajendra Prasad c) Gandhi (D) Patel
2. **Who has powers among the following to amend Indian constitution** ( )
   a) Parliament b) President c) Supreme court d) Lok Sabah
3. **Which part consisting Directive principles of state policy in our constitution.** ( )
   a) 2nd Part b) 3rd Part c) 4th Part d) 4A Part
4. **Constitution is merely a copy of the 1935 Act** ( )
   a) Maulana Hasrat Mohani b) KM Munshi c) Ranjan Thakur d) Kumar choudari
5. **Which of the following statements is correct in relating to draft constitution** ( )
   a) 315 Articles b) The largest draft constitution c) 8 Schedules d) All
6. **Constitutional Drafting Committee Chairman __.** ( )
   a) Ambedkar b) Nehru c) Gandhi d) Patel

1 MARK QUESTIONS **5X1 = 5 M**

7. **What do you mean by a republic?**
8. **What is drafting committee?**
9. **What is Preamble?**
10. **What include in Concurrent list?**
11. **What is Amendment?**

2 MARK QUESTIONS **2X2 = 4 M**

12. **The constitution of India begins with statement "We the people of India" Do you think this claim to represent all the people of India was justified?**
13.

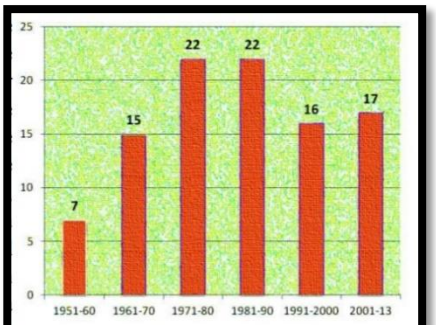

Graph 1 : Since the Constitution was adopted on 26th January 1950 till 2013

Read the following Bar Graph and comment on in two sentences

4 MARK QUESTIONS **2X4 = 8 M**

14. **What are salient features of 73rd constitutional amendment?**
15. **Write a short note on Basic principles of Indian constitution?**

DCEB

VZM

SOCIAL STUDIES – 10th CLASS

ASSIGNMENT – 18

Topic: **Independent India: The first 30years 1947-77**

20 M

MCQ **6X1/2 = 3 M**

1. **Women in Switzerland got right to vote in …Year** ( )
   a) 1961 b) 1918 c) 1971 d) 1952
2. **Anti- Hindi movement started in … state.** ( )
   a) Kerala b) Tamilinadu c) Andhrapradesh d) Karnataka
3. **…. Article gave autonomous status to Jammu and Kashmir.** ( )
   a) 256 b) 356 c) 375 d) 370
4. **Who quoted that '' Mumbai must belong to Maharashtra'' …** ( )
   a) Hindu Mahasabha b) RSS c) NCP d) Siva sena
5. **Emergency was announced by…** ( )
   a) Rajiv Gandhi b) Patel c) Indira Gandhi d) Lal Bahudur sastri
6. **Present name of East Pakistan is _____.** ( )
   a) Nepal b) Bhutan c) China d) Bangladesh

1 MARK QUESTIONS **5X1 = 5 M**

7. **Who wrote the book '' Indian experience with the democratic elections"?**
8. **SRC means?**
9. **What reforms done by Indira Gandhi?**
10. **What is Emergency?**
11. **What is one party dominance?**

2 MARK QUESTIONS **2X2 = 4 M**

12. **Write about the situations during emergency period?**
13. **Write some measures taken by Indira Gandhi under the left turn?**

4 MARK QUESTIONS **2X4 = 8 M**

14. **What were the major changes in political system after 1967 elections?**
15. **Language became a central rallying point in Indian politics on many occasions, either as unifying force or as divisive element. Identify these instances and describe them?**

DCEB

VZM

SOCIAL STUDIES – 10th CLASS

ASSIGNMENT – 19

Topic: Emerging Political Trends: 1977- 2000

_____

20 M

MCQ **6X1/2 = 3 M**

1. **In June 1978 Operation Barga launched in _.** ( )
   a) Haryana b) Punjab c) Kerala d) West Bengal
2. **_____ initiated telecom revolution in India.** ( )
   a) Gandhi b) Modi c) Indira d) Rajiv Gandhi
3. **____introduced Liberalisation in India in 1991.** ( )
   a) DMK b) Congress c) BJP d) NDA
4. **Example for the National Party____** ( )
   a) Congress b) YSRCP c) Janasena d) TDP
5. **…… First non-congress prime minister.** ( )
   a) Deva gouda b) Morarjee Desai c) Charan Singh d) VP singh
6. **Farmers of Maharashtra fought under the leadership of ____** ( )
   a) Bal Thackeray b) Sardar c) Patel d) Sharad Joshi

1 MARK QUESTIONS **5X1 = 5 M**

7. **What is coalition government?**
8. **Who played an important role in bringing together all the anti-congress and anti-Emergency parties**
9. **Who was Bhindranwale and what was his demand?**
10. **What is called the telecom revolution?**
11. **What is the aim of operation Barga depend?**

2 MARK QUESTIONS **2X2 = 4 M**

12. **What reforms were started by Rajiv Gandhi to our country?**
13.

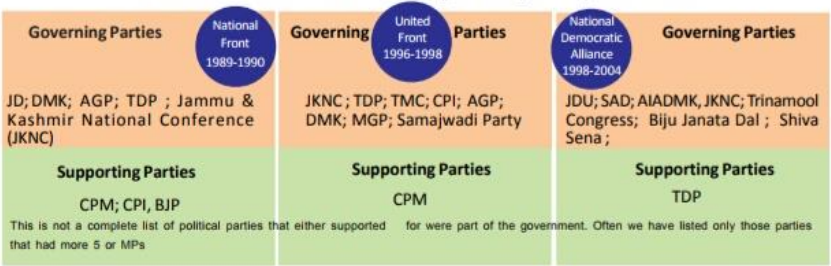

Read the following Picture and answer the below questions.

Coalition Governments and some political parties from 1980's

   a. What was the period of united front government?
   b. Which parties were part in National front government?

4 MARK QUESTIONS **2X4 = 8 M**

14. **Compare the similarities and differences between Assam and Punjab movements. What kind of challenge did they pose to our political system?**
15. **Identify the major changes in party system during the second phase of Independence.**

DCEB VZM

SOCIAL STUDIES – 10th CLASS

ASSIGNMENT – 20

Topic: **Post- war World and India**

20 M

MCQ **6X1/2 = 3 M**

1. **In 1968 in Iraq _____ came to power with the slogan of „Arab Nationalism‟.** ( )
   a) Saddam Hussein b) Arafat c) Nasar d) Karzai
2. **The prominent cause of cold war was _____** ( )
   a) The non-agreement to the disarmament policy. b) The rivalry among the industrialized countries. c)Ideological difference between super powers. d) The rivalry among the colonial powers.
3. **. In 2014 UNO has _____ members.** ( )
   a) 220 b) 204 c) 193 d) 186
4. **The „Zionist Movement' was developed by** ( )
   a) Christians b) Nazis c) Jews d) Arabs
5. **India -China signed Panchasheel Pact in** ( )
   a) 1954 b) 1962 c) 1969 d) 1947
6. **. After 1965 war India & Pakistan signed a treaty in** ( )
   a) Tashkent b) Pakistan c) India d) UNO

1 MARK QUESTIONS **5X1 = 5 M**

7. **Who are the permanent members of the Security Council?**
8. **Explain the 'Veto power'?**
9. **What was called the 'Zionist movement?'**
10. **Expand POK?**
11. **What is IPKF?**

2 MARK QUESTIONS **2X2 = 4 M**

12. **"The ethnic conflicts affected India's relations with Srilanka." Justify.**
13.

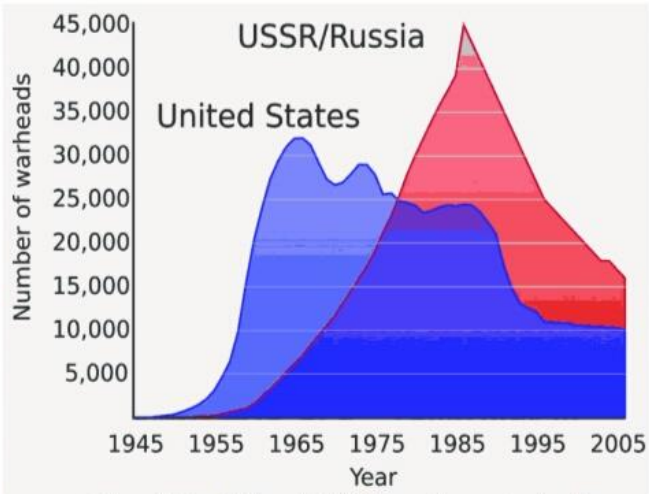

Graph 1 : US and USSR nuclear stockpiles

Comment on the following graph

4 MARK QUESTIONS **2X4 = 8 M**

14. What are the different roles done by United Nations in order to build peace in the world?

15.

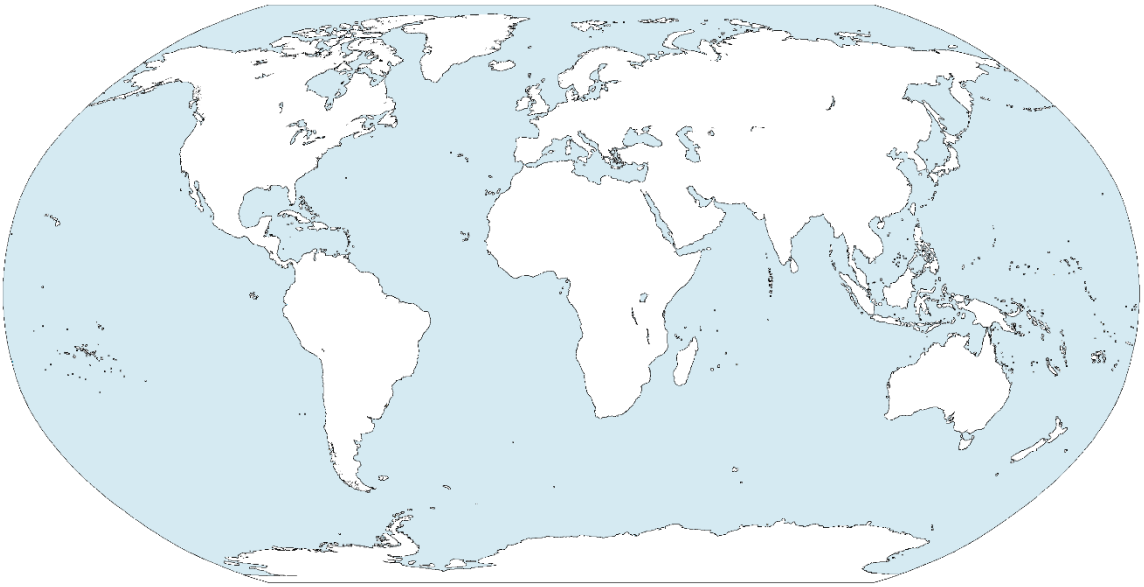

Identyfy the following countries in the World out line map.

a. USSR
b. USA
c. Italy
d. Japan

DCEB

VZM

SOCIAL STUDIES – 10th CLASS

ASSIGNMENT – 21

Topic: Social Movements in Our Times

_____

20 M

MCQ **6X1/2 = 3 M**

1. **Meira Paibi means ____.** ( )
   a) Torch bearers b) Path finders c) Followers d) Protection force
2. **Supreme court Judge appointed to look into the possibility of repealing AFSPA was _( )**
   a) K.G. Balakrishnan b) K.L. Shahny c) Nariman d) BP JeevanReddy
3. **USA conducted underwater nuclear tests in 1971 in** ( )
   a) Los Angels b) Boston c) Alaska d) New York
4. **Chernobyl Nuclear plant was in …** ( )
   a) USSR b) Poland c) Hungary d) USA
5. **Silent Valley in Kerala located in … Ghats** ( )
   a) Nilagiris b) Western Ghats c) Eastern Ghats d) Vindhya
6. **Who was a famous writer, sought to dismantle the socialist system.** ( )
   a) Alexander Solzhenitsyn b) Andrei Sakharov c) A & B d) Stalin

1 MARK QUESTIONS **5X1 = 5 M**

7. **What is Green peace movement?**
8. **What is meant by Civil disobedience?**
9. **What are civil rights?**
10. **Write two slogans on Anti-Arrack?**
11. **What is meant by rehabilitation?**

2 MARK QUESTIONS **2X2 = 4 M**

12. **"Write about START?**
13. **Suggest some solutions about environmental issues?**

4 MARK QUESTIONS **2X4 = 8 M**

14. What are the basic features/ demands of social movements?

15.

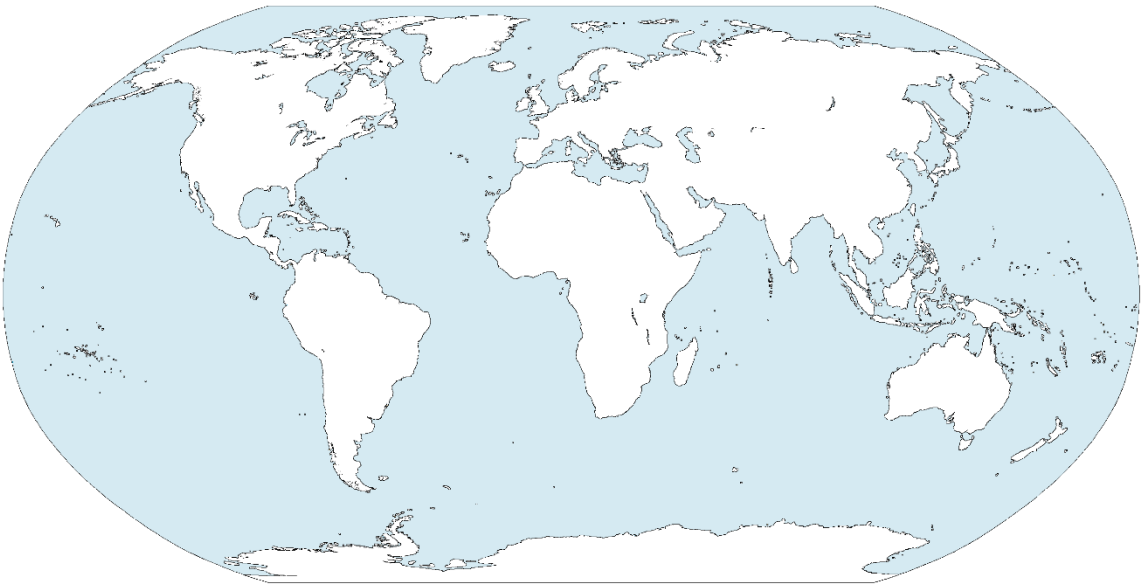

Identify the following countries in the World out line map.

a. Yugoslavia
b. Indonesia
c. Belgium
d. India

DCEB

VZM

SOCIAL STUDIES – 10th CLASS

ASSIGNMENT – 22

Topic: Citizens and the Government

_____

20 M

MCQ **6X1/2 = 3 M**

1. ____ can make amendments in RTI Act. ( )
   a) Supreme court b) Parliament c)A State Assembly d) Prime Minister
2. The Public information officer of your school. ( )
   a) Headmaster b) Social Assistant c) Physical Education Teacher d) First Assistant
3. Juvenile Justice Act was made in ____ ( )
   a) 1956 b) 1986 c) 1960 d) 1952
4. The information relating to this is not accessible. ( )
   a) a) Health b) Roads c) Military intelligence d) All
5. RTI ensures the government to _____. ( )
   a) Conduct welfare programmes b) Make Laws c) Change d) to promote Transparency
6. Legal services authority act made in ( )
   a) 1987 b) 1994 c) 2002 d) 2005

1 MARK QUESTIONS **5X1 = 5 M**

7. Give some examples of information
8. Is right to Information a fundamental right?
9. Expand NALSA?
10. Expand RTI?
11. What is Lok Adalt?

2 MARK QUESTIONS **2X2 = 4 M**

12. Write any two exemptions for disclosure of information? Or Not accessible information to citizens?
13. What are the objectives / aims of Lok adalt?

4 MARK QUESTIONS **2X4 = 8 M**

14. RTI Act resembles the true spirit of democracy. How do you justify?
15. What do you think on the eligible criteria for free legal services and nature of cases under this Act?

DCEB

VZM

SOCIAL STUDIES – 10th CLASS

ASSIGNMENT – 23

Topic: ABBREVATIONS, SLOGANS & YEARS (Paper-1)

20 M

ABBREVATIONS 10X1 = 10 M

1. IST
2. GMT
3. GDP
4. UNDP
5. HDI
6. DDT
7. MGNREGA
8. E.mail
9. SEZ
10. ICDS

SLOGANS 5X1 = 5 M

11. Water conservation
12. Global warming
13. Control Population
14. Girl Education
15. Food Security

YEARS 5X1 = 5 M

16. The Emigration Act
17. Economic liberalisation
18. AP WALTA act
19. Aila cyclone
20. National food security Act

DCEB

VZM

SOCIAL STUDIES – 10th CLASS

ASSIGNMENT – 24

Topic: ABBREVATIONS, SLOGANS & YEARS (Paper-2)

20 M

ABBREVATIONS 10X1 = 10 M

1. NITI ayog
2. UNESCO
3. USSR
4. IWSM
5. CCP
6. NNDP
7. NAM
8. LTTE
9. START
10. PIO

SLOGANS 2X1 = 2 M

11. Prevention of Wars
12. Environment Protection

YEARS 8X1 = 8 M

13. Triple Entente (Britain,France, Russia)
14. Implementation of Five year plan in Russia
15. Independence to Nigeria
16. Official language Act
17. Bandung Conference
18. Bhopal gas disaster
19. Total prohibition of Arrack
20. Immoral traffic (Prevention) Act

DCEB

VZM

SOCIAL STUDIES – 10th CLASS

ASSIGNMENT – 25

Topic: HEADQUARTERS, BOOKS & QUOTATIONS (Paper-2)

_____

20 M

ORGANISATIONS - HEADQUARTERS 10X1 = 10 M

1. UNO
2. WHO
3. Green peace
4. NATO
5. UNESCO
6. UNICEF
7. WTO
8. CENTO
9. International court of Justice
10. Election commission of Indai

BOOKS - AUTHORS 5X1 = 5 M

11. Salient Spring
12. Animal Farm
13. Mein Camp
14. The Indian Experience with Democratic
15. The History of Soviet Collective form

QUOTATIONS - PERSONS 5X1 = 5 M

16. "Untouchability in any form is abolished and imposition of any disability only on that account shall be affence."
17. 'The nation is moving throwing away the shell of its past political And possibly social structure and fashioning for itself a new garment In its own making'
18. ''Out of every rupee spent on the poor barely 15 paise reaches them!''
19. ''We have emerged from this war the most powerful nation in the world''
20. ''We were born from the belly of the Narmada, we are not afraid to die in her lap''